Group Work 1, Section [redacted] 2.9

The Major Curve Pieces

1. What can we say about g, g', and g'' for each of these segments of the graph of $y = g(x)$?

(a)

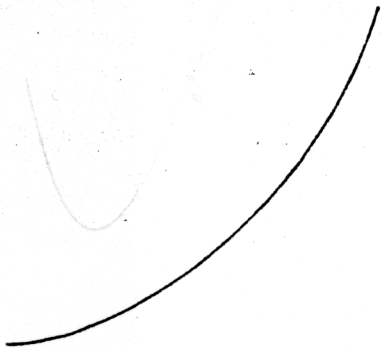

(b)

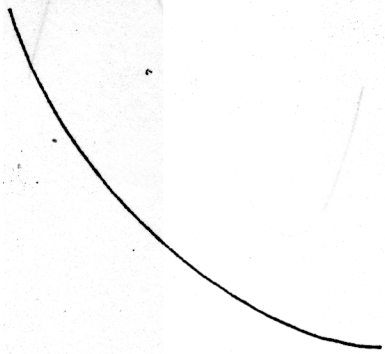

(c)

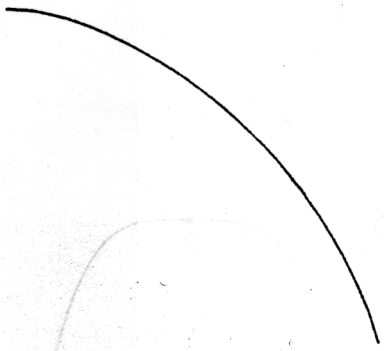

(d)

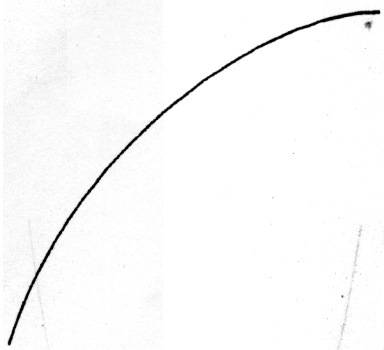

2. What can we say about the values of g, g', and g'' at each of the following points P on the graph of $y = g(x)$?

(a)

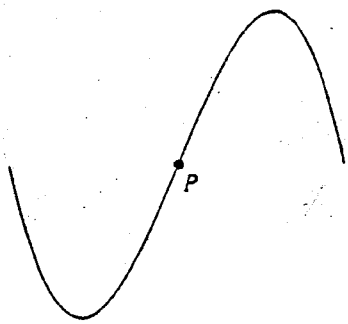

(b)

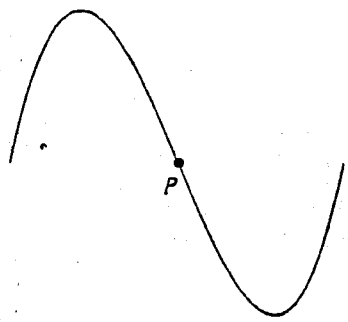

(c)

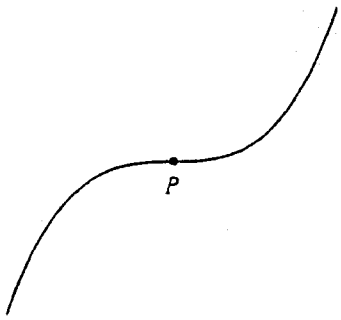

(d)

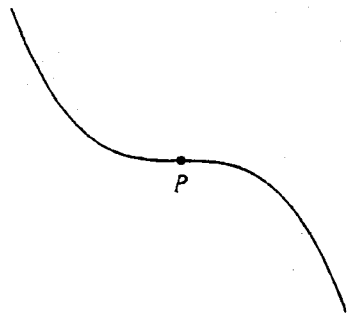

(e)

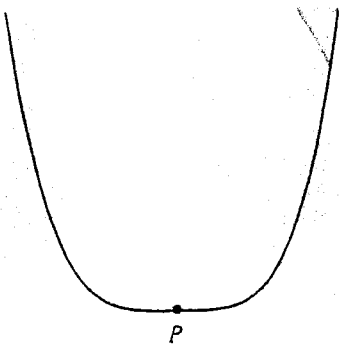

(f)

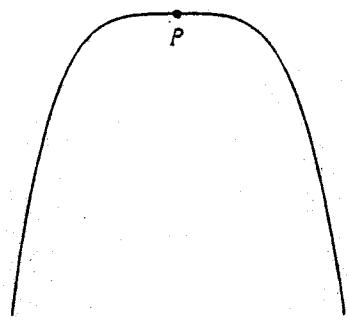